December 1-5

Name_____

DREAM

Daily Review Examples Applying Math

MONDAY

$$\begin{array}{r} 9 \\ \times \quad \square \\ \hline 7\ 2 \end{array} \qquad \begin{array}{r} 7 \\ \times \quad \square \\ \hline 5\ 6 \end{array} \qquad \begin{array}{r} \square \\ \times \quad 6 \\ \hline 2\ 4 \end{array} \qquad \begin{array}{r} \square \\ \times \quad 8 \\ \hline 2\ 4 \end{array}$$

a.

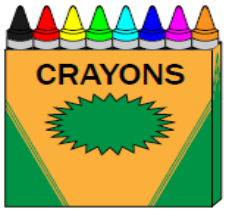

Jacob bought 6 packs of crayons. How many crayons does he have in all?

_____ x _____ = _____

b.

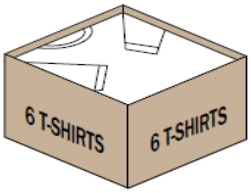

The store has 9 boxes of t-shirts. How many t-shirts do they have altogether?

_____ x _____ = _____

TUESDAY

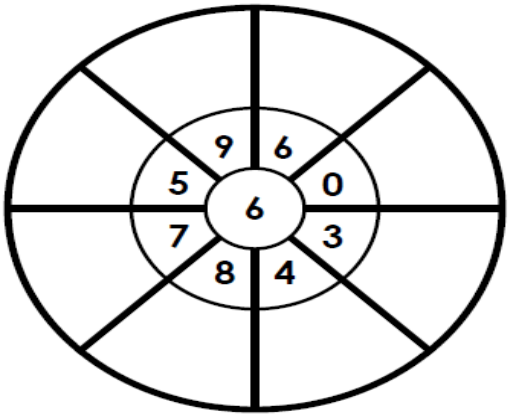

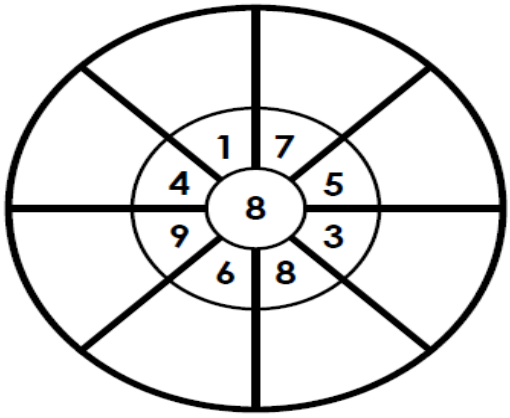

c.

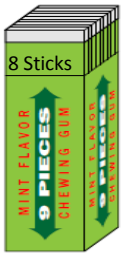

Jennifer has 8 packs of gum. How many sticks of gum does she have in all?

_____ x _____ = _____

d.

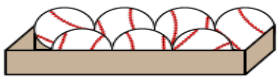

Coach Johnson bought 7 boxes of baseballs. How many baseballs does he have in all?

_____ x _____ = _____

Woodruff Elementary

Dream Team

WEDNESDAY

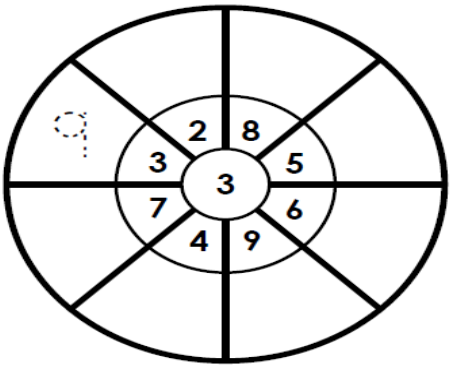

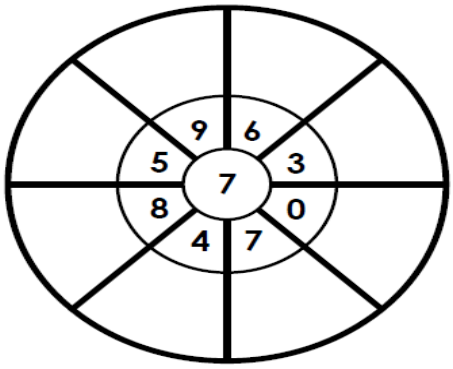

e.

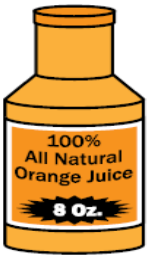

Marcus bought 7 bottles of orange juice. How many total ounces does he have?

_____ x _____ = _____

f.

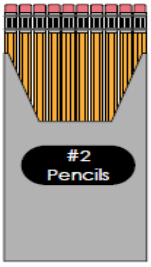

Mrs. Janice bought 10 boxes of pencils for her class. How many pencils does she have in all?

_____ x _____ = _____

THURSDAY

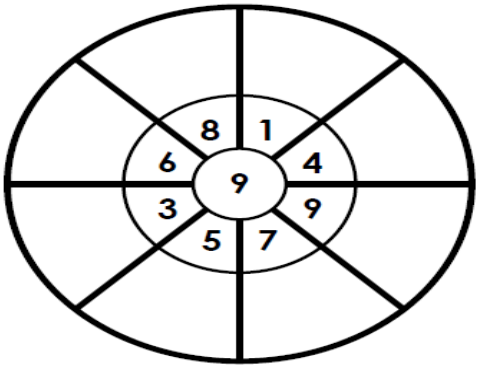

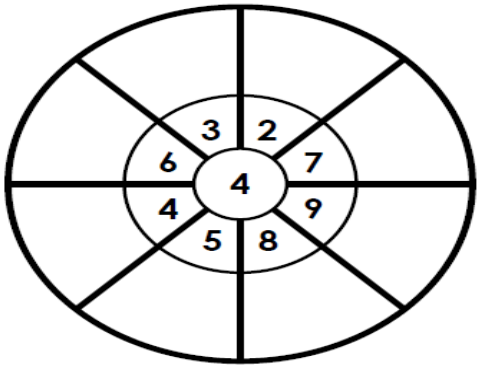

g.

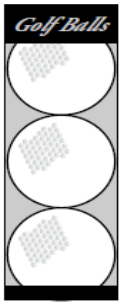

Chris buys 8 packs of golf balls. How many golf balls does he have altogether?

_____ x _____ = _____

★

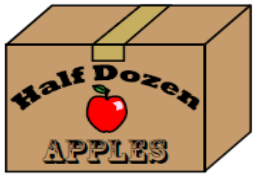

Carla has 5 boxes of apples. How many total apples does she have?

_____ x _____ = _____